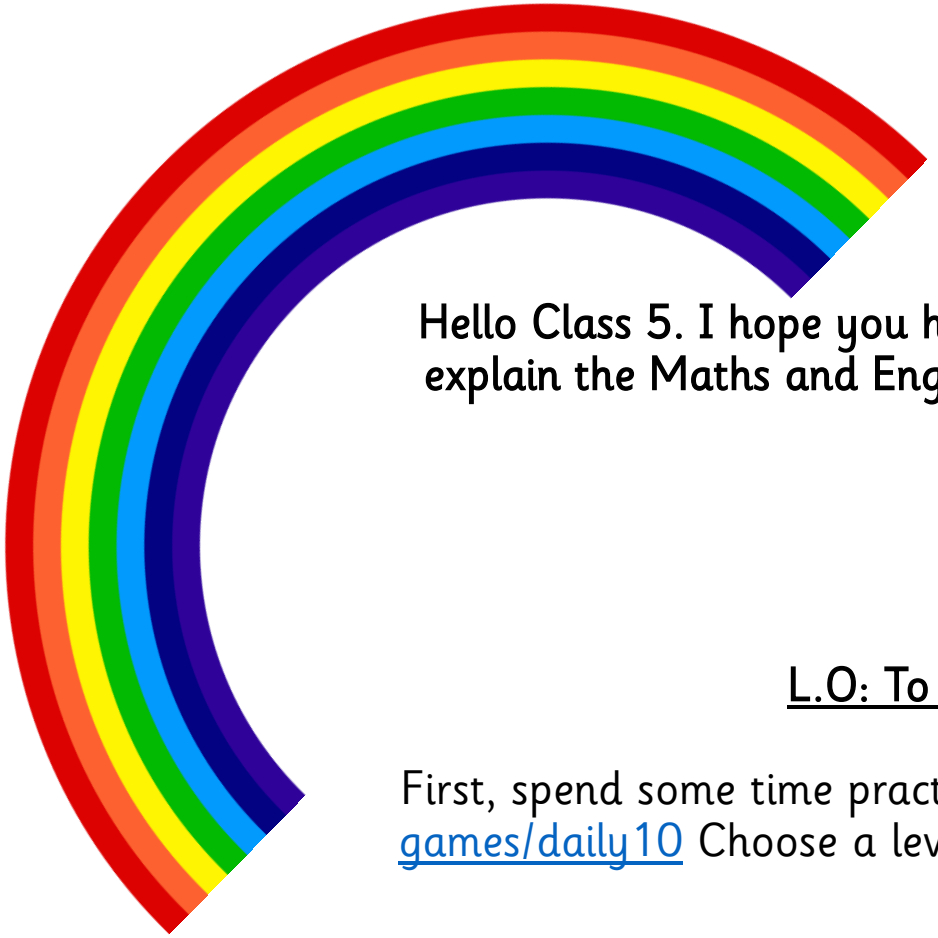

Hello Class 5. I hope you have had a great week! Please read through the slides which explain the Maths and English tasks for today. As usual, all work can be completed in your home learning books.

Maths Learning

Thursday 2nd April
L.O: To revise 24 hour clocks and use timetables

First, spend some time practising your mental maths https://www.topmarks.co.uk/maths-games/daily10 Choose a level suitable for you (either 4, 5 or 6) and an activity that you would like to practise.

You should then choose a timetable challenge to complete (A, B or C).
Please draw any tables neatly into your books. Remember,
when calculating time intervals you should use a number line to help.
Have a look at my example on the next page.

An example of working out
Time intervals

e.g

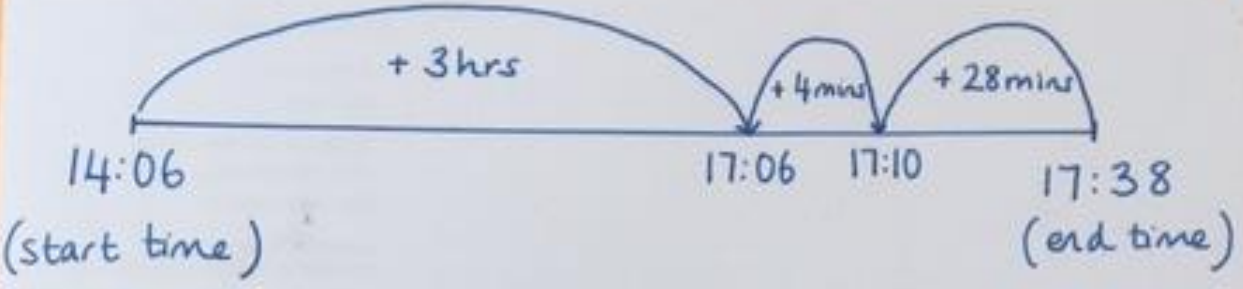

To find the duration of this journey...

3hrs + 4mins + 28mins = 3hrs 32mins

Or e.g

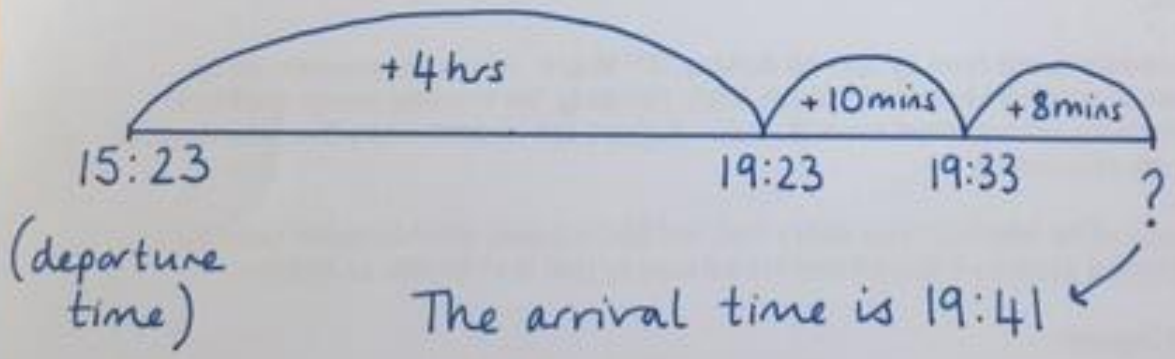

To find the arrival time...
(journey takes 4hrs 18mins)

The arrival time is 19:41

Destination	Journey A	Journey B	Journey C
London	10:20	11:30	16:40
Derby	12:20		18:00
Sheffield	12:40	13:10	18:30
York	13:20	13:55	19:15
Newcastle	14:25	14:40	
Duration			3 hours

1. Journey B takes 1 hour to get from London to Derby. What time do you arrive at Derby?

_____

2. Journey C takes a total of 3 hours. What time does it arrive at Newcastle?

_____

3. How long does journey A take? _____

4. You need to be at York for 13:30. Which is the best journey to take?

_____

5. You arrive at Sheffield train station at 18:10. How long do you have to wait for the next train to Newcastle? _____

6. How many stations does the 11:30 train stop at before it reaches York?

_____

	Sunday Train Times		
Destination	Journey A	Journey B	Journey C
London	12:20	13:30	18:40
Derby			
Sheffield			
York			
Newcastle			
Duration			

7. Sunday trains run exactly 2 hours later than the rest of the week. Fill in the timetable above.

Challenge A

Destination	Journey A	Journey B	Journey C
London	10:15	11:30	16:40
Derby	12:15		18:05
Sheffield	12:40	13:10	18:30
York	13:20	13:55	19:15
Newcastle	14:05	14:35	
Duration			3 hours

1. Journey B takes 1 hour 15 minutes to get from London to Derby. What time do you arrive at Derby? _____
2. Journey C takes a total of 3 hours. What time does it arrive at Newcastle?
   _____
3. How long do journeys A and B take? _____
4. You need to be at York for 13:30. Which is the best journey to take?
   _____
5. You get to Sheffield at 16:50. How long do you have to wait for the next train to Newcastle? _____
6. How many stations does the 11:30 train stop at before it reaches York?
   _____

Destination	Journey D	Journey E	Journey F
London	22:15	23:30	04:40
Derby			
Sheffield			
York			
Newcastle			
Duration			

7. Journeys D, E and F run exactly 12 hours later than journeys A, B and C. Fill in the timetable above.

Challenge B

Destination	Journey A	Journey B	Journey C
London	10:17	11:37	16:43
Derby	12:12		18:08
Sheffield	12:38	13:08	18:27
York	13:16	13:58	19:14
Newcastle	14:06	14:34	
Duration			3 hours and 5 minutes

1. Journey B takes 1 hour and 16 minutes to get from London to Derby. What time do you arrive at Derby? _____
2. Journey C takes a total of 3 hours and 5 minutes. What time does it arrive at Newcastle? _____
3. How long do journeys A and B take? _____
   What is the difference in time? _____
4. You need to be at York for an appointment at 14:30. Which is the best journey to take? _____
   How much spare time will you have in York before your appointment? _____
5. You arrive at Sheffield train station at 16:50. How long do you have to wait for the next train to Newcastle? _____
6. How many stations does the 11:37 train stop at before it reaches York? _____

Destination	Journey D	Journey E	Journey F
London			
Derby			
Sheffield			
York			
Newcastle			
Duration			

7. Journeys D, E and F run exactly 11 hours 35 minutes later than journeys A, B and C. Fill in the timetable above.

Challenge C

English Learning

Thursday 2nd April
L.O: To answer questions about a text

Your task is to read through the text on the following page and answer the questions. You should write your answers as full sentences into your home learning book.

If you have time, I would like you to find the definitions of some of the key words from the text. You can use a dictionary for this part of the work.

If you can, take a photo of your work and send it to me. I will post the answers to the questions tomorrow so that you can mark your own work.

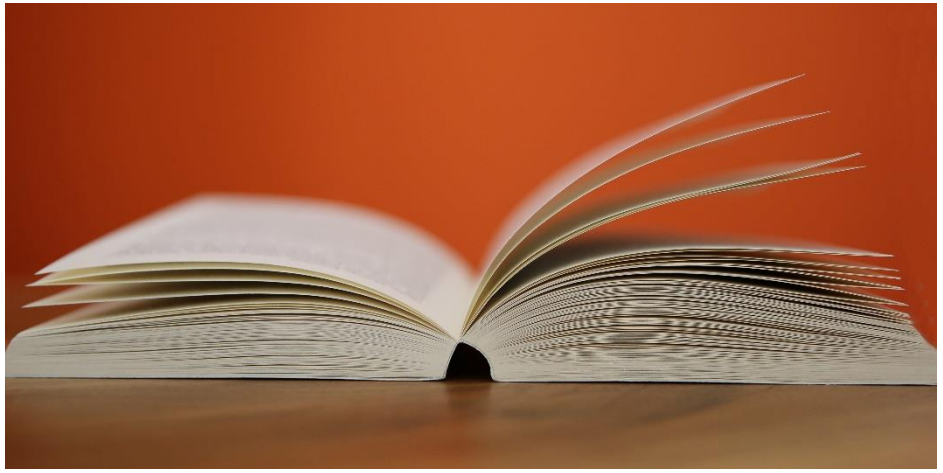

Easter Fair

Flintwood Manor are hosting an extravagant

EASTER FAIR

SATURDAY 20TH APRIL, 11AM – 5PM

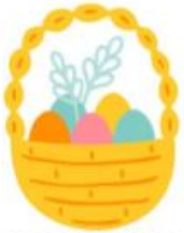

There will be 5 exhilarating Easter egg hunts throughout the day.

You can keep and enjoy all of the eggs that you discover!

Try not to get lost in the mesmerising maze around our extensive land!

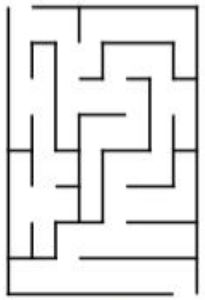

Participate in our Easter egg decorating competition.

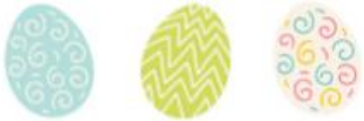

The most quirky design will be rewarded with a prize!

Visit our variety of international food and drink stalls.

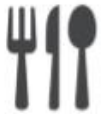

Partake in our raffle for the chance to win a luxury Easter hamper.

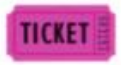

Easter Fair
Follow-Up Work

1. What type of text is this?

2. Name 3 features which tell you this is a poster.

3. What is the purpose of the poster?

4. Where will the Easter Fair be?

5. How long is the Easter Fair running for?

6. Find two phrases that the writer has used to capture the reader's interest.

7. Is the maze small or large? How do you know?

8. Describe an Easter egg design that would not win the competition. Explain why.

9. What types of food may be sold on their international food and drink stalls?

10. What items do you think might be in the luxury Easter hamper?

11. Summarise the activities taking place at the fair in one sentence.

12. Which of the activities would you most like to do at the fair?

Easter Fair – Vocab 1

Write the definitions for the words below.

manor	
hosting	
extravagant	
exhilarating	
mesmerising	
extensive	
participate	
quirky	
variety	
international	
partake	
luxury	